Exam

Name_____

MULTIPLE CHOICE. Choose the one alternative that best completes the statement or answers the question.

Solve the problem. Express your answer as an integer or simplified fraction.

1) $-\frac{1}{5}(x - 15) + \frac{1}{6}(x + 6) = x + 6$ 1) _____

A) $\left\{-\frac{120}{31}\right\}$ B) $\left\{-\frac{60}{31}\right\}$ C) $\left\{-\frac{240}{31}\right\}$ D) $\left\{-\frac{300}{31}\right\}$

Answer: B

2) $7x - (5x - 1) = 2$ 2) _____

A) $-\frac{1}{12}$ B) $\frac{1}{2}$ C) $\frac{1}{12}$ D) $-\frac{1}{2}$

Answer: B

3) $\frac{x}{6} - 4 = \frac{x}{3} - 3$ 3) _____

A) - 14 B) - 2 C) 14 D) - 6

Answer: D

4) $-3(4x + 5) - 1 = -5(x + 2) + 4x$ 4) _____

A) $\left\{-\frac{6}{11}\right\}$ B) $\left\{-\frac{6}{13}\right\}$ C) $\left\{\frac{14}{11}\right\}$ D) $\left\{\frac{2}{11}\right\}$

Answer: A

5) $\frac{5x - 7}{5} = \frac{7x + 3}{2}$ 5) _____

A) $-\frac{29}{25}$ B) $\frac{29}{45}$ C) $-\frac{1}{25}$ D) $\frac{1}{45}$

Answer: A

6) $\frac{x}{16} - \frac{5}{8} = \frac{x + 6}{8}$ 6) _____

A) - 22 B) - 11 C) - 16 D) - 17

Answer: A

7) Solve: $\frac{x - 2}{3} - \frac{x - 3}{6} = \frac{3 - x}{2} - 3$ 7) _____

A) 3 B) - 3 C) - 2 D) 2

Answer: C

Solve the inequality and graph. Express your answer in interval notation.

8) $7x + 4 > 6x + 11$ 8) _____

A) $(-\infty, 7]$

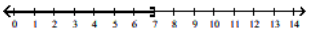

B) $(7, \infty)$

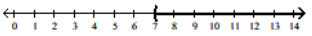

C) $(15, \infty)$

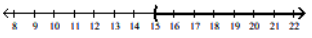

D) $[7, \infty)$

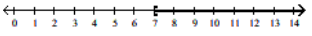

Answer: B

9) $-4(3x - 2) < -16x - 20$ 9) _____

A) $[-7, \infty)$

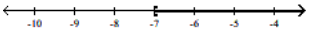

B) $(-\infty, -7]$

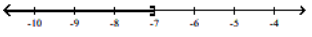

C) $(-\infty, -7)$

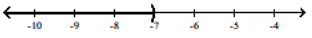

D) $(-7, \infty)$

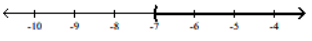

Answer: C

10) $16x - 4 > 4(3x - 2)$ 10) _____

A) $(-\infty, -1]$

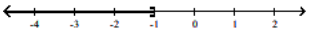

B) $(-\infty, -1)$

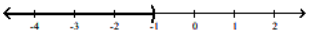

C) $(-1, \infty)$

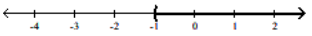

D) $[-1, \infty)$

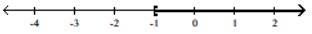

Answer: C

11) $-4(-2 - x) < 6x + 19 - 11 - 2x$ 11) _____

A) $(-\infty, \infty)$

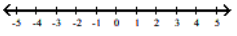

B) $(-\infty, 0)$

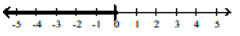

C) $(-\infty, 8)$

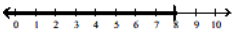

D) $\varnothing$

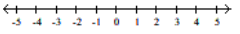

Answer: D

12) $-20 \le -3x + 1 \le -8$ 12) _____

A) [-7, -3]

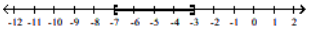

B) [3, 7]

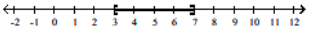

C) (3, 7)

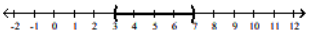

D) (-7, -3)

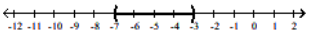

Answer: B

Solve the formula for the specified variable.

13) $S = 2\pi rh + 2\pi r^2$ for h 13) _____

A) $h = \frac{S}{2\pi r} - 1$ B) $h = 2\pi(S - r)$ C) $h = \frac{S - 2\pi r^2}{2\pi r}$ D) $h = S - r$

Answer: C

14) $7x + 10y = 19$ for y 14) _____

A) $-7x - 10y = -19$ B) $y = \frac{7}{10}x + \frac{19}{10}$

C) $y = 7x - 19$ D) $y = -\frac{7}{10}x + \frac{19}{10}$

Answer: D

15) $F = \frac{9}{5}C + 32$ for C 15) _____

A) $C = \frac{9}{5}(F - 32)$ B) $C = \frac{F - 32}{9}$ C) $C = \frac{5}{9}(F - 32)$ D) $C = \frac{5}{F - 32}$

Answer: C

16) Solve: $D = \frac{4}{5}(mx - mb)$ for m 16) _____

A) $m = \frac{4D}{5(x - b)}$ B) $m = \frac{5D}{4(x - b)}$ C) $m = \frac{4D}{5(x + b)}$ D) $m = \frac{5D}{4(x + b)}$

Answer: B

Solve the problem.

17) Find the Celsius temperature (to the nearest degree) when Fahrenheit temperature is 50° by solving the equation $50 = \frac{9}{5}C + 32$, where F is the Fahrenheit temperature (in degrees) and C is the Celsius temperature. 17) _____

A) 122°C B) 24°C C) 96°C D) 10°C

Answer: D

18) At a local grocery store the demand for ground beef is approximately 50 pounds per week when the price per pound is $4, but is only 40 pounds per week when the price rises to $5.50 per pound. Assuming a linear relationship between the demand x and the price per pound p, express the price as a function of demand. Use this model to predict the demand if the price rises to $5.80 per pound. 18) _____

A) p = 0.15x + 11.5; 38 pounds
B) p = - 0.15x - 11.5; 40 pounds
C) p = - 0.15x + 11.5; 38 pounds
D) p = 11.5x + -0.15; 40 pounds

Answer: C

19) Assume that the price per unit d of a certain item to the consumer is given by the equation d = 35 - .10x, where x is the number of units in demand. The price per unit from the supplier is given by the equation s = .2x + 20, where x is the number of units supplied. Find the equilibrium price and the equilibrium quantity. 19) _____

A) equilibrium price: $35 per unit; equilibrium quantity: 50 units
B) equilibrium price: $30 per unit; equilibrium quantity: 50 units
C) equilibrium price: $50 per unit; equilibrium quantity: 30 units
D) equilibrium price: $20 per unit; equilibrium quantity: 50 units

Answer: B

20) A piece of equipment was purchased by a company for $10,000 and is assumed to have a salvage value of $3,000 in 10 years. If its value is depreciated linearly from $10,000 to $3,000, find a linear equation in the form V = mt + b, t time in years, that will give the salvage value at any time t, $0 \le t \le 10$. 20) _____

A) V = - 700t - 10,000
B) T = - 700V + 10,000
C) V = 700t + 10,000
D) V = - 700t + 10,000

Answer: D

21) You have $50,000 and wish to invest part at 10% and the rest at 6%. How much should be invested at each rate to produce the same return as if it all had been invested at 9%? 21) _____

A) $37,000 at 6%, $13,000 at 10%
B) $37,500 at 6%, $12,500 at 10%
C) $37,000 at 10%, $13,000 at 6%
D) $37,500 at 10%, $12,500 at 6%

Answer: D

Determine whether the slope of the line is positive, negative, zero, or undefined.

22) 22) _____

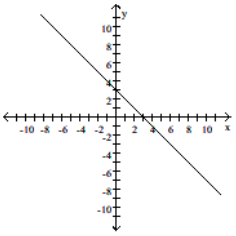

A) negative B) positive C) undefined D) zero

Answer: A

23) 23) _____

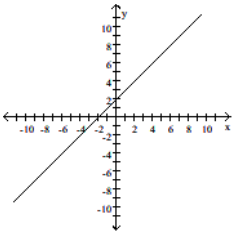

A) undefined B) negative C) positive D) zero

Answer: C

24) 24) _____

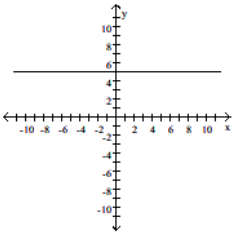

A) undefined B) zero C) negative D) positive

Answer: B

25) 25) _____

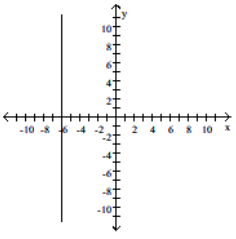

A) positive B) undefined C) negative D) zero

Answer: B

Graph the linear equation and determine its slope, if it exists.

26) $3x + 5y = 11$ 26) _____

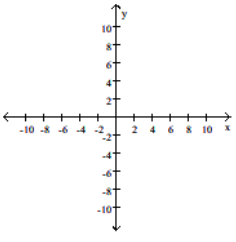

A) slope: $-\frac{3}{4}$

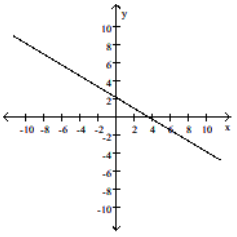

B) slope: $\frac{3}{4}$

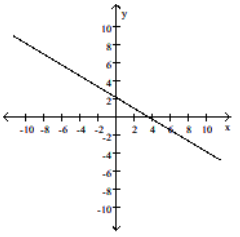

C) slope: $\frac{3}{4}$

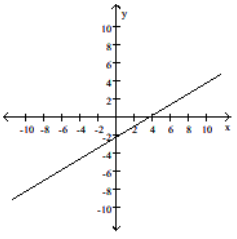

D) slope: $-\frac{3}{4}$

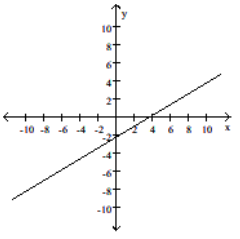

Answer: A

27) $2x - 5y = 20$ 27) _____

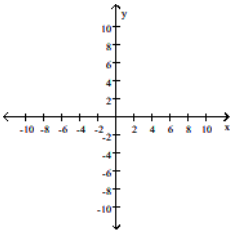

A) slope = $-\frac{2}{5}$

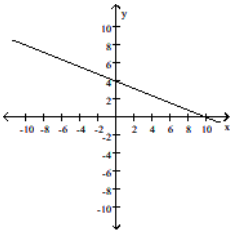

B) slope = $\frac{2}{5}$

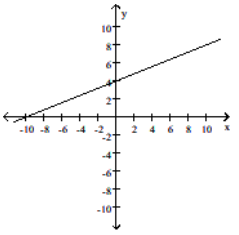

C) slope = $-\frac{2}{5}$

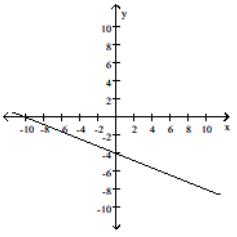

D) slope = $\frac{2}{5}$

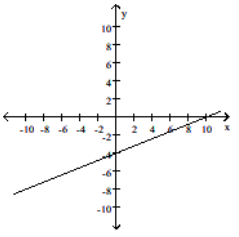

Answer: D

Find the slope and y intercept of the graph of the equation.

28) y = 3x - 6 28) _____

A) Slope = 3, y intercept = 6
B) Slope = 6, y intercept = 3
C) Slope = -6, y intercept = 3
D) Slope = 3, y intercept = -6

Answer: D

29) y = -4x + 7 29) _____

A) Slope = -4, y intercept = 7
B) Slope = -7, y intercept = -4
C) Slope = 7, y intercept = -4
D) Slope = 4, y intercept = -7

Answer: A

30) $y = \frac{5}{2}x - \frac{3}{2}$ 30) _____

A) Slope = $-\frac{3}{2}$; y intercept = $\frac{5}{2}$

B) Slope = $\frac{5}{2}$; y intercept = $-\frac{3}{2}$

C) Slope = $\frac{3}{2}$; y intercept = $\frac{5}{2}$

D) Slope = $\frac{5}{2}$; y intercept = $\frac{3}{2}$

Answer: B

31) $y = -\frac{1}{2}x + 3$ 31) _____

A) Slope = 2; y intercept = 1

B) Slope = $\frac{1}{2}$; y intercept = 3

C) Slope = $-\frac{1}{2}$; y intercept = 3

D) Slope = $\frac{1}{2}$; y intercept = 1

Answer: C

32) $y = -\frac{x}{2} - 6$ 32) _____

A) Slope = $-\frac{1}{2}$; y intercept = 6

B) Slope = -6; y intercept = $\frac{1}{2}$

C) Slope = $-\frac{1}{2}$; y intercept = -6

D) Slope = -6; y intercept = $-\frac{1}{2}$

Answer: C

33) $y = x - 5$ 33) _____

A) Slope = -5; y intercept = 1

B) Slope = -5; y intercept = -1

C) Slope = 0; y intercept = 5

D) Slope = 1; y intercept = -5

Answer: D

Write an equation of the line with the indicated slope and y intercept.

34) Slope = 3, y intercept = -4 34) _____

A) $y = 3x - 4$

B) $y = -3x - 4$

C) $y = 4x - 3$

D) $y = 4x + 3$

Answer: A

35) Slope = -3, y intercept = 5 35) _____

A) $y = -3x + 5$

B) $y = 5x - 3$

C) $y = -3x - 5$

D) $y = 3x + 5$

Answer: A

36) Slope = $\frac{5}{2}$; y intercept = $-\frac{3}{2}$ 36) _____

A) $y = \frac{5}{2}x - \frac{3}{2}$

B) $y = \frac{3}{2}x - \frac{5}{2}$

C) $y = -\frac{3}{2}x + \frac{5}{2}$

D) $y = \frac{5}{2}x + \frac{3}{2}$

Answer: A

37) Slope = $-\frac{4}{5}$; y intercept = $\frac{18}{5}$ 37) _____

A) $y = -\frac{4}{5}x + \frac{18}{5}$ B) $y = -\frac{5}{4}x + \frac{18}{5}$ C) $y = \frac{4}{5}x + \frac{8}{5}$ D) $y = -\frac{4}{5}x - \frac{18}{5}$

Answer: A

38) Slope = $-\frac{1}{2}$; y intercept = 4 38) _____

A) $y = \frac{x}{2} + 4$ B) $y = -\frac{x}{2} + 4$ C) $y = 4x + \frac{1}{2}$ D) $y = 4x - \frac{1}{2}$

Answer: B

39) Slope = 1; y intercept = -4 39) _____

A) $y = -x - 4$ B) $y = -4x - 1$ C) $y = x - 4$ D) $y = -4x + 1$

Answer: C

Provide an appropriate response.

40)

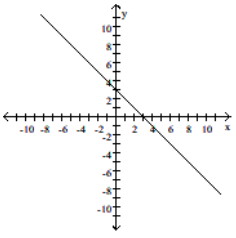

Use the graph to find the slope-intercept form of the equation of the line. 40) _____

A) $y = x + 3$ B) $y = 3x$ C) $y = -x + 3$ D) $y = x - 3$

Answer: C

41)

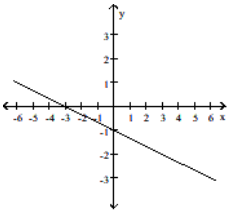

Write the equation of the line in the following graph. 41) _____

A) $f(x) = \frac{1}{3}x + 1$ B) $f(x) = -\frac{1}{3}x + 1$ C) $f(x) = -\frac{1}{3}x - 1$ D) $f(x) = \frac{1}{3}x - 1$

Answer: C

42) Find the slope of the line $3x + 4y = 11$. 42) _____

A) 0 B) $-\frac{4}{3}$ C) $-\frac{3}{4}$ D) $\frac{3}{4}$

Answer: C

43)

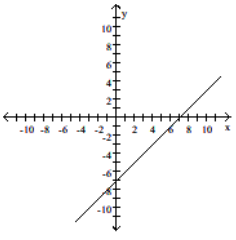

Use the graph to find the slope, x-intercept and y-intercept of the line. 43) _____

A) slope = -1
x-intercept = (7, 0)
y-intercept = (0, -7)

B) slope = 1
x-intercept = (0, 7)
y-intercept = (-7, 0)

C) slope = 1
x-intercept = (7, 0)
y-intercept = (0, -7)

D) slope = - 1
x-intercept = (-7, 0)
y-intercept = (0, 7)

Answer: C

44) Graph the linear function defined by $f(x) = \frac{2}{3}x + 2$ and indicate the slope and intercepts. 44) _____

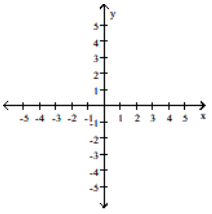

A) x-intercept = 3; y-intercept = -2; slope $\frac{2}{3}$

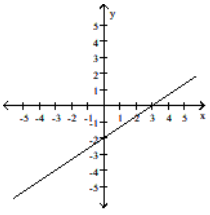

B) x-intercept = -3; y-intercept = 2; slope $\frac{2}{3}$

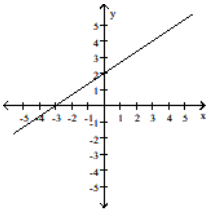

C) x-intercept = -2; y-intercept = 3; slope $\frac{2}{3}$

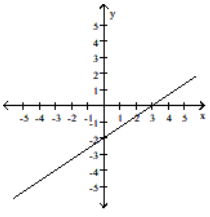

D) x-intercept = 2; y-intercept = -3; slope $\frac{2}{3}$

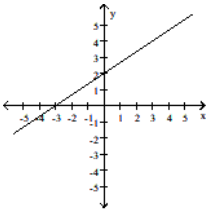

Answer: B

Graph the equation.

45) $42 + 7y = 0$ 45) _____

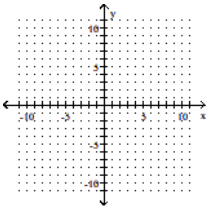

A)

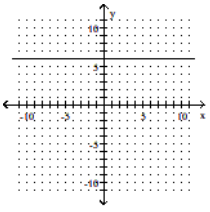

B)

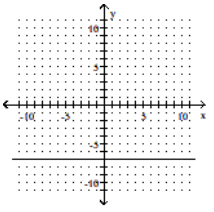

C)

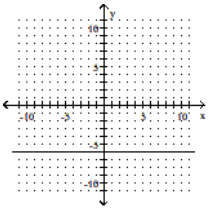

D)

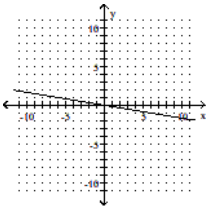

Answer: C

Provide an appropriate response.

46) Find the line passing through the two points. Write the equation in standard form. 46) _____
(10, 9) and (10, 1)

A) $x + y = 19$ B) $x + y = 11$ C) $y = 9$ D) $x = 10$

Answer: D

47) Find the line passing through the two points. Write the equation in standard form. 47) _____
(-3, 6) and (6, 6)

A) $-2x - y\ 0$ B) $-x - 2y = 0$ C) $y = 6$ D) $x = -2$

Answer: C

Write the slope-intercept equation ($y = mx + b$) for a line with the given characteristics.

48) $m = -4$, y-intercept $(0, -7)$ 48) _____

A) $y = -7x - 4$ B) $y = -4x$ C) $4x + y = -7$ D) $y = -4x - 7$

Answer: D

49) $m = 3$, passing through $(1, -2)$ 49) _____

A) $y = 3x - 5$ B) $y = 5x - 3$ C) $y - 5 = 3x$ D) $y = 3x$

Answer: A

Provide an appropriate response.

50) Find the standard form of the equation of the line with slope of $-\frac{2}{7}$ and passing through $(4, 4)$. 50) _____

A) $2x - 7y = 36$ B) $2x + 7y = -36$ C) $2x + 7y = 36$ D) $7x + 2y = -36$

Answer: C

Find the slope of the line containing the given points.

51) $(5, -2)$; $(-6, 2)$ 51) _____

A) $\frac{11}{4}$ B) $-\frac{11}{4}$ C) $\frac{4}{11}$ D) $-\frac{4}{11}$

Answer: D

52) $(6, 1)$ and $(6, -4)$ 52) _____

A) -4 B) $-\frac{1}{4}$ C) 0 D) Undefined

Answer: D

53) $(-5, 2)$ and $(0, 2)$ 53) _____

A) 0 B) $\frac{5}{2}$ C) $-\frac{5}{2}$ D) Undefined

Answer: A

Provide an appropriate response.

54) Find the standard form of the equation of the line passing through the two points. 54) _____
$(2, -6)$ and $(-9, 6)$

A) $12x + 11y = -42$ B) $-12x + 11y = -42$
C) $8x - 15y = -18$ D) $-8x + 15y = -18$

Answer: A

55) Write the equation of a line that passes through $(3, 9)$ and $(0, -7)$. Write the final answer in the form $Ax + By = C$ where A, B, and C are integers with no common divisors (other than ± 1) and $A > 0$. 55) _____

A) $-16x + 3y = 21$ B) $3x - 16y = 21$ C) $16x - 3y = -21$ D) $16x - 3y = 21$

Answer: D

56) Write the equation of a line that passes through $(-1, 4)$ and $(5, -1)$. Write the final answer in the form $Ax + By = C$ where A, B, and C are integers with no common divisors (other than ± 1) and $A > 0$. 56) _____

A) $-5x + 6y = 19$ B) $5x - 6y = 19$ C) $5x + 6y = 19$ D) $5x + 6y = -19$

Answer: C

Solve the problem.

57) The cost of manufacturing a computer part is related to the quantity produced, x, during a production run. When 100 parts are produced, the cost is $300. When 600 parts are produced, the cost is $4800. Find an equation of the line relating quantity produced to cost. Write the final answer in the form C = mx + b. 57) _____

A) C = 600x + 9 B) C = 9x C) C = 9x - 600 D) C = 9x + 600

Answer: C

58) The cost for labor associated with fixing a washing machine is computed as follows: There is a fixed charge of $25 for the repairman to come to the house, to which a charge of $20 per hour is added. Find an equation that can be used to determine the labor cost, C, of a repair that takes x hours. Write the final answer in the form C = mx + b. 58) _____

A) C = 45x B) C = 20x + 25 C) C = -20x + 25 D) C = 25x + 20

Answer: B

59) A small company that makes hand-sewn leather shoes has fixed costs of $320 a day, and total costs of $1200 per day at an output of 20 pairs of shoes per day. Assume that total cost C is linearly related to output x. Find an equation of the line relating output to cost. Write the final answer in the form C = mx + b. 59) _____

A) C = 60x + 320 B) C = 60x + 1520 C) C = 44x + 320 D) C = 44x + 1520

Answer: C

60) Using a phone card to make a long distance call costs a flat fee of $0.85 plus per $0.19 minute starting with the first minute. Find the total cost of a phone call which lasts 8 minutes. 60) _____

A) $2.37 B) $1.52 C) $8.16 D) $6.00

Answer: A

61) The mathematical model C = 600 x + 30,000 represents the cost in dollars a company has in manufacturing x items during a month. Using this model, how much does it cost to produce 600 items? 61) _____

A) $390,000 B) $0.08 C) $50.00 D) $360,000

Answer: A

Use the graph to find the average rate of change.

62) 62) _____

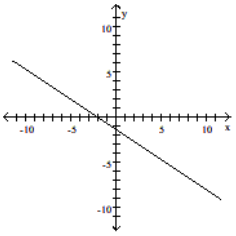

A) $\frac{2}{3}$ B) $\frac{3}{2}$ C) $-\frac{2}{3}$ D) $-\frac{3}{2}$

Answer: C

63) 63) _____

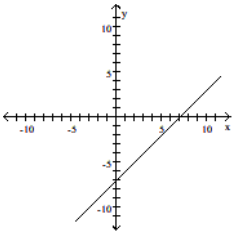

A) -7 B) -1 C) 7 D) 1

Answer: D

Provide an appropriate response.

64) Given two points (x_1, y_1) and (x_2, y_2), the ratio of the change in y to the change in x is called. 64) _____

A) equilibrium point B) break-even point
C) slope D) x-intercept

Answer: C

Use the REGRESSION feature on a graphing calculator.

65) The paired data below consists of the temperature on randomly chosen days and the amount of a certain kind of plant grew (in millimeters). 65) _____

Temp, x	62	76	50	51	71	46	51	44	79
Growth, y	36	39	50	13	33	33	17	6	16

Find the linear function that predicts a plant's growth as a function of the temperature. Round your answer to two decimal places.

A) $y = -9.19x^3 + 0.11x^2 - 2.90x + 6.54$
B) $y = 0.21x + 14.57$
C) $y = 14..57x + 0.21$
D) $y = -0.06x^2 + 7.20x - 191.23$

Answer: B

66) The use of bottled water in the United States has shown a steady increase in recent years. The table shows the annual per capita consumption for the years 1995 - 2001. 66) _____

Year	1995	1996	1997	1998	1999	2000	2001
Gallons/person	4.4	5.1	5.7	6.4	7.3	8.0	10.2

With x being the years since 1995, find the linear function that represents this data. Round your answer to two decimal places.

A) $y = 0.89x + 4.07$
B) $y = 4.07x + 0.89$
C) $y = 0.04x^3 - 0.23x^2 + 1.01x + 4.35$
D) $y = 0.1x^2 + 0.29x + 4.57$

Answer: A

67) A study was conducted to compare the average time spent in the lab each week versus course grade for computer students. The results are recorded in the table below. 67) _____

Hours in lab	10	11	16	9	7	15	16	10
Grade (percent)	96	51	62	58	89	81	46	51

Use linear regression to find a linear function that predicts a student's course grade as a function of the number of hours spent in lab.

A) $y = 0.930 + 44.3x$
B) $y = 44.3 + 0.930x$
C) $y = 1.86 + 88.6x$
D) $y = 88.6 - 1.86x$

Answer: D

68) In the table below, x represents the number of years since 2000 and y represents sales (in thousands of dollars) of a clothing company. Use the regression equation to estimate sales in the year 2006. Round to the nearest thousand dollars. 68) _____

Year x	1	2	3	4	5
Sales y	84	76	39	30	26

A) $8,000
B) $2,000
C) $14,000
D) $20,000

Answer: B

69) For some reason the quality of production decreased as the year progressed at a flash drive manufacturing plant. The following data represent the percentage of defective flash drives produced at the plant in the corresponding month of the year. 69) _____

Month, x	2	3	5	7	8	9	12
% defective, y	1.3	1.6	2.0	2.4	2.6	2.8	3.1

Use the regression equation with values rounded to four decimals to predict the percentage of defective drives in month 6, June.

A) 2.20% B) 2.15% C) 2.3% D) 2.0%

Answer: B

70) Efficiency experts rate employees according to job performance and attitude. The results for several randomly selected employees are given below. 70) _____

Attitude, x	59	63	65	69	58	77	76	69	70	64
Performance, y	72	67	78	82	75	87	92	83	87	78

Find the regression line which can be used to predict performance rating if attitude rating is known.

A) $y = 92.3 - 0.669x$ B) $y = -47.3 + 2.02x$
C) $y = 11.7 + 1.02x$ D) $y = 2.81 + 1.35x$

Answer: C

Solve the problem.

71) Suppose the sales of a particular brand of MP3 player satisfy the relationship $S = 200x + 3800$, where S represents the number of sales in year x, with $x = 0$ corresponding to 2002 . Find the number of sales in 2005. 71) _____

A) 4200 B) 12,600 C) 4400 D) 6400

Answer: C